Grade: First
Focal Point: Geometry

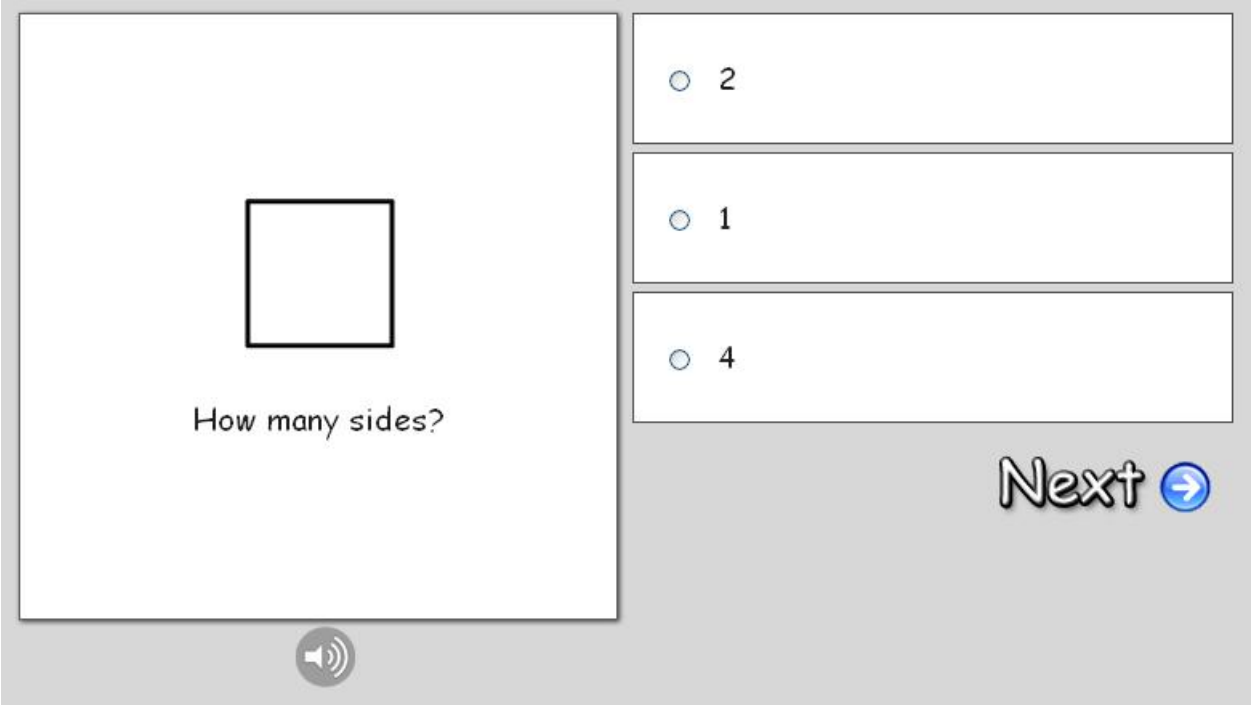

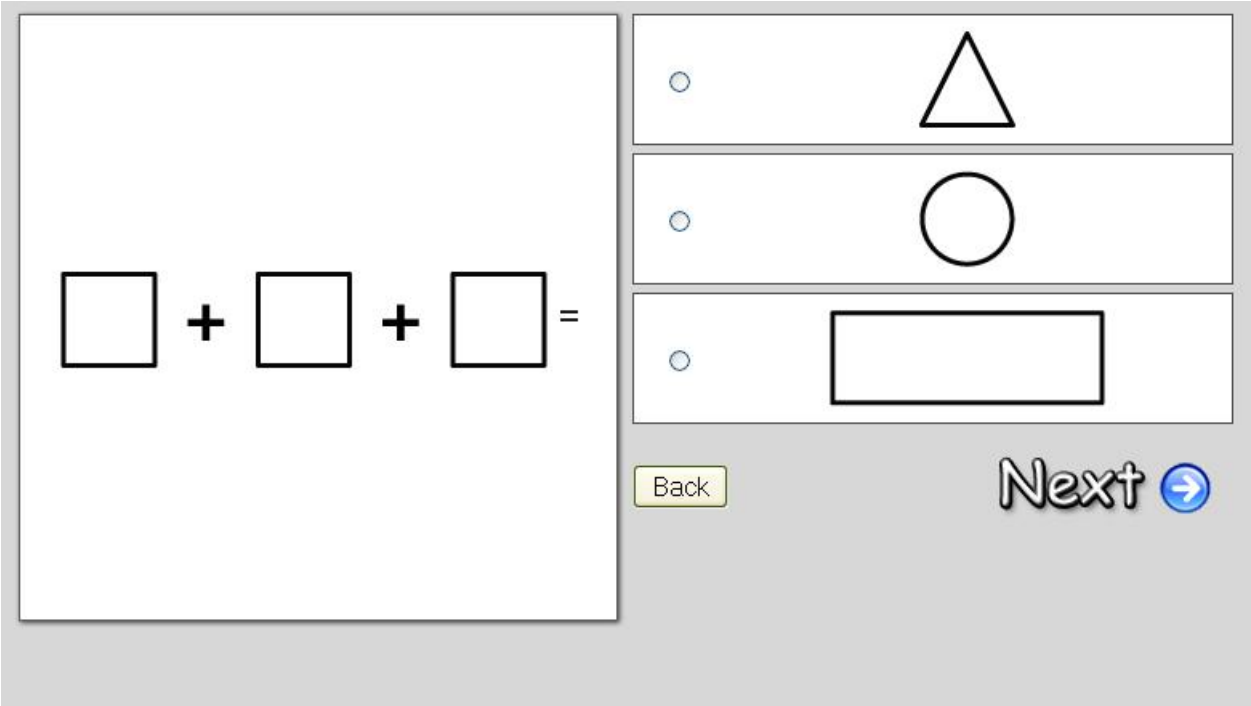

© University of Oregon Center on Teaching and Learning. All rights reserved.

Grade: First
Focal Point: Number and Operations

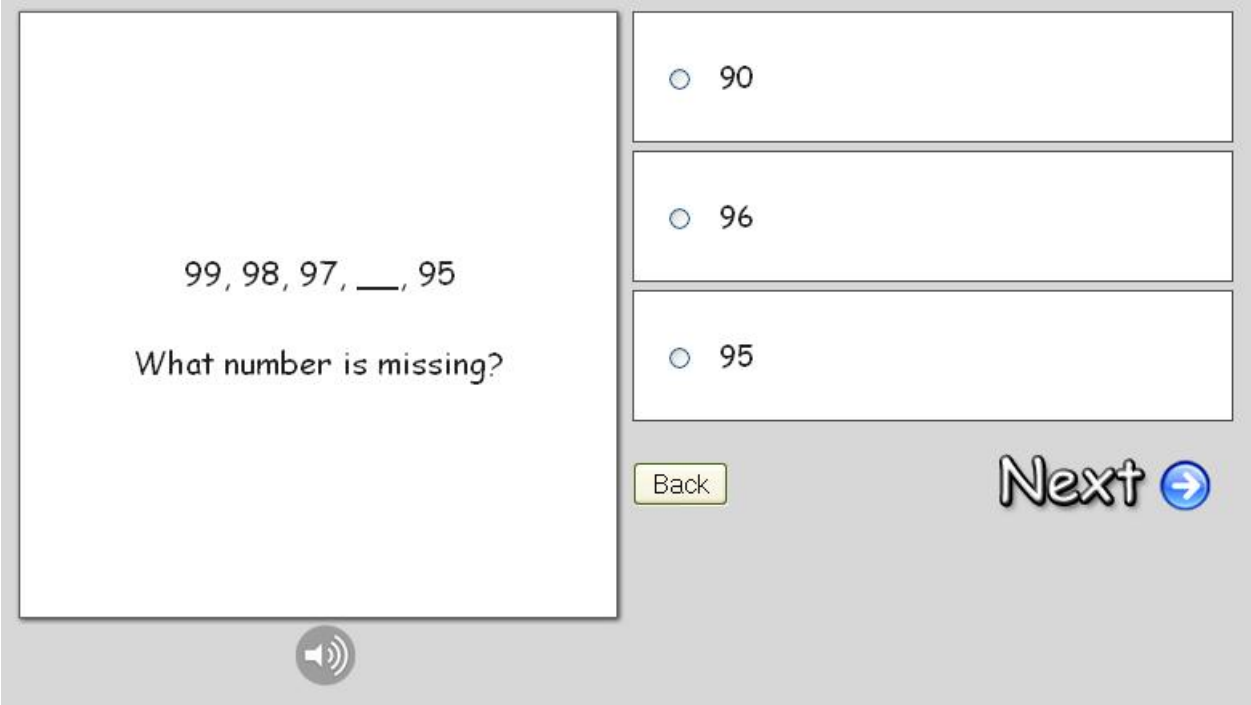

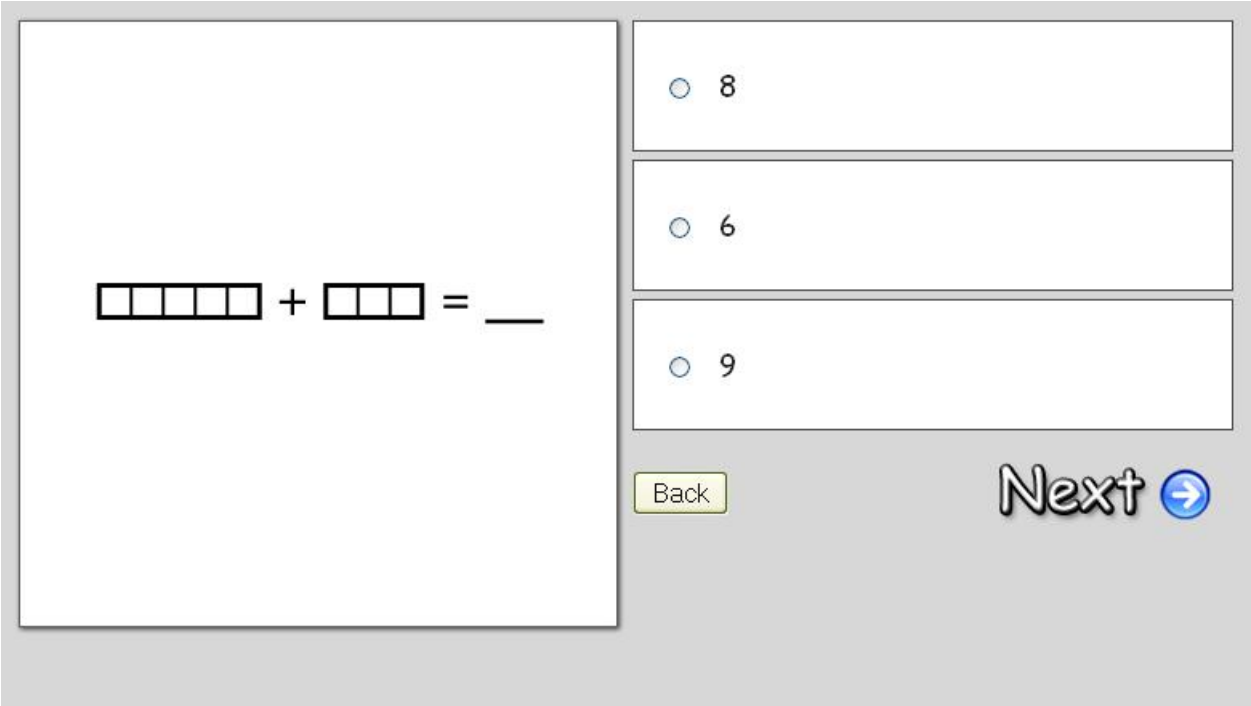

© University of Oregon Center on Teaching and Learning. All rights reserved.

Grade: First
Focal Point: Number and Operations and Algebra

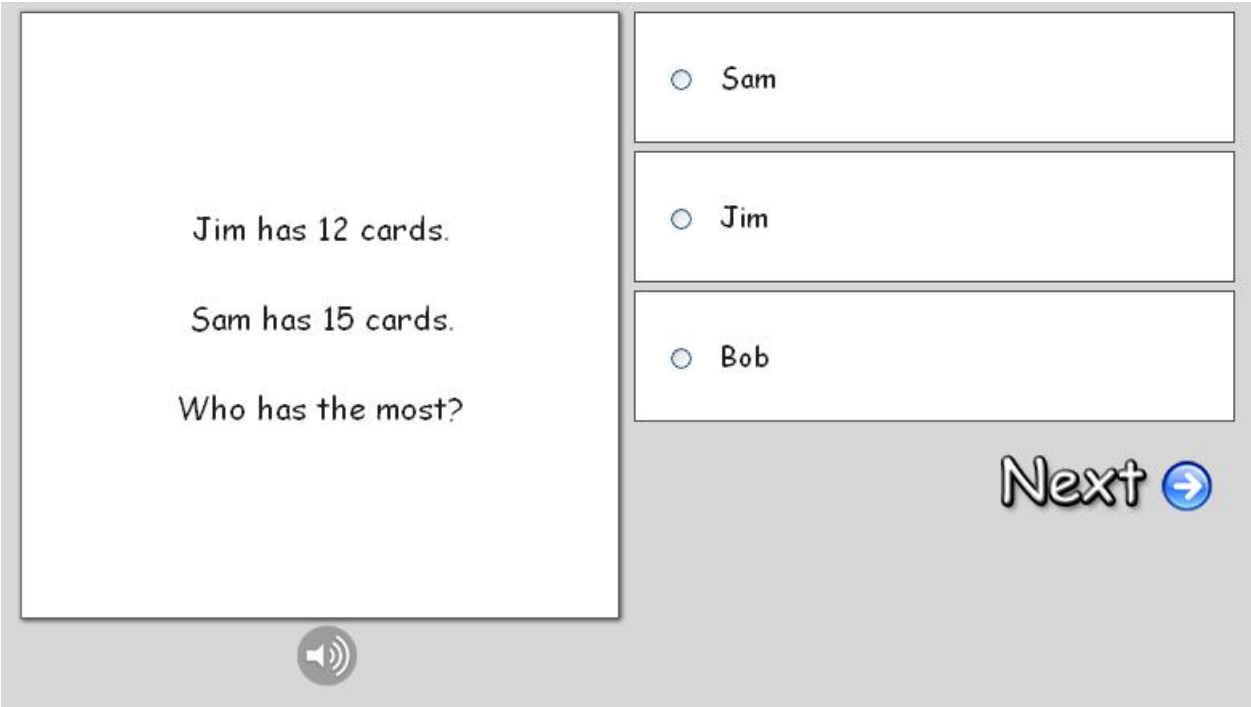

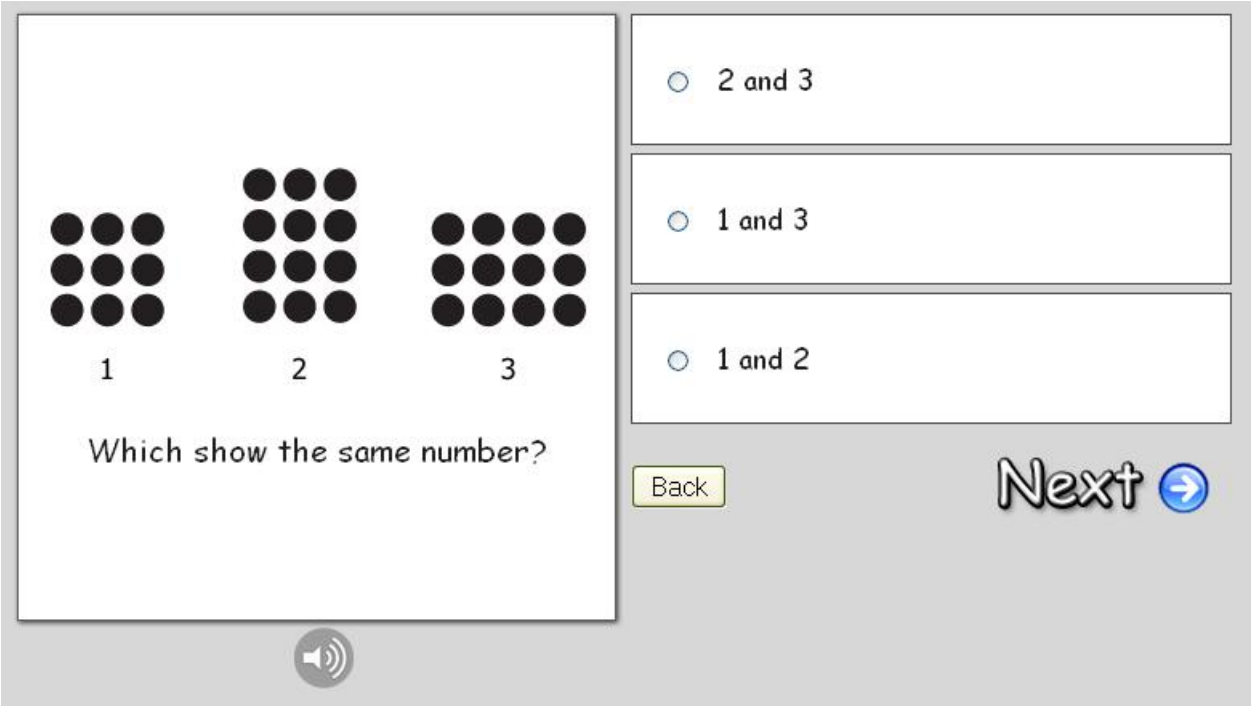

© University of Oregon Center on Teaching and Learning. All rights reserved.