Grade: Kindergarten
Focal Point: Geometry

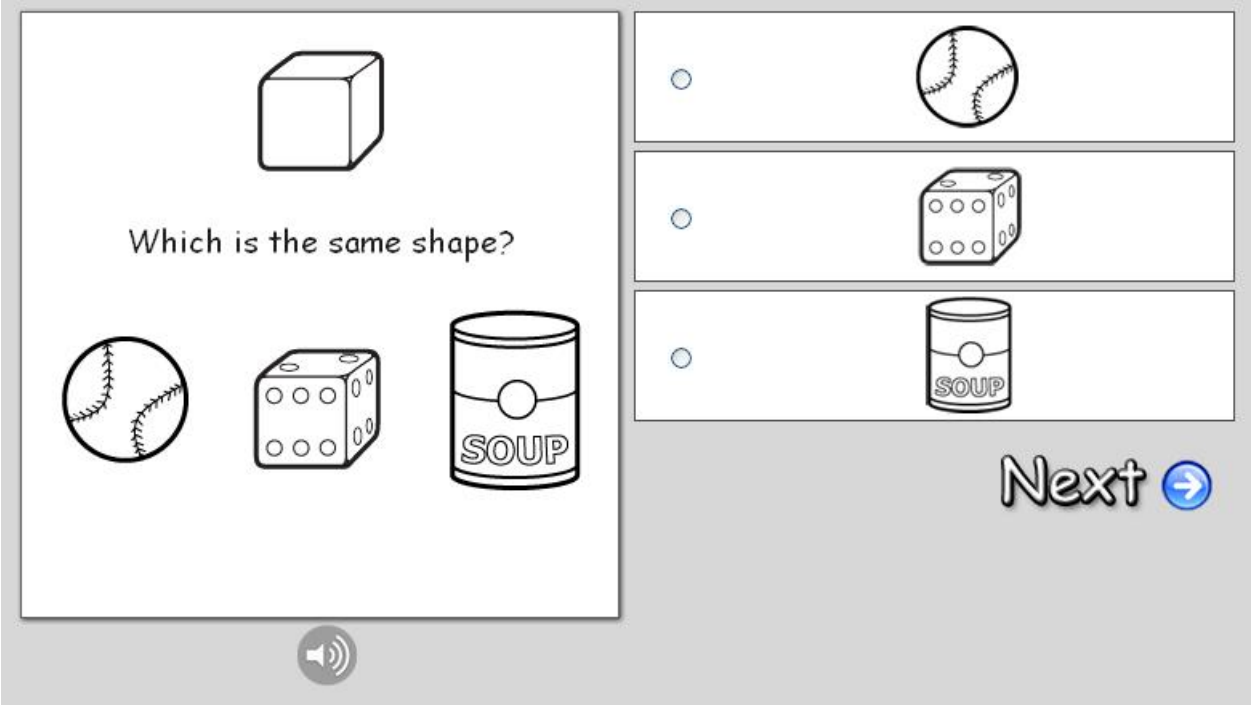

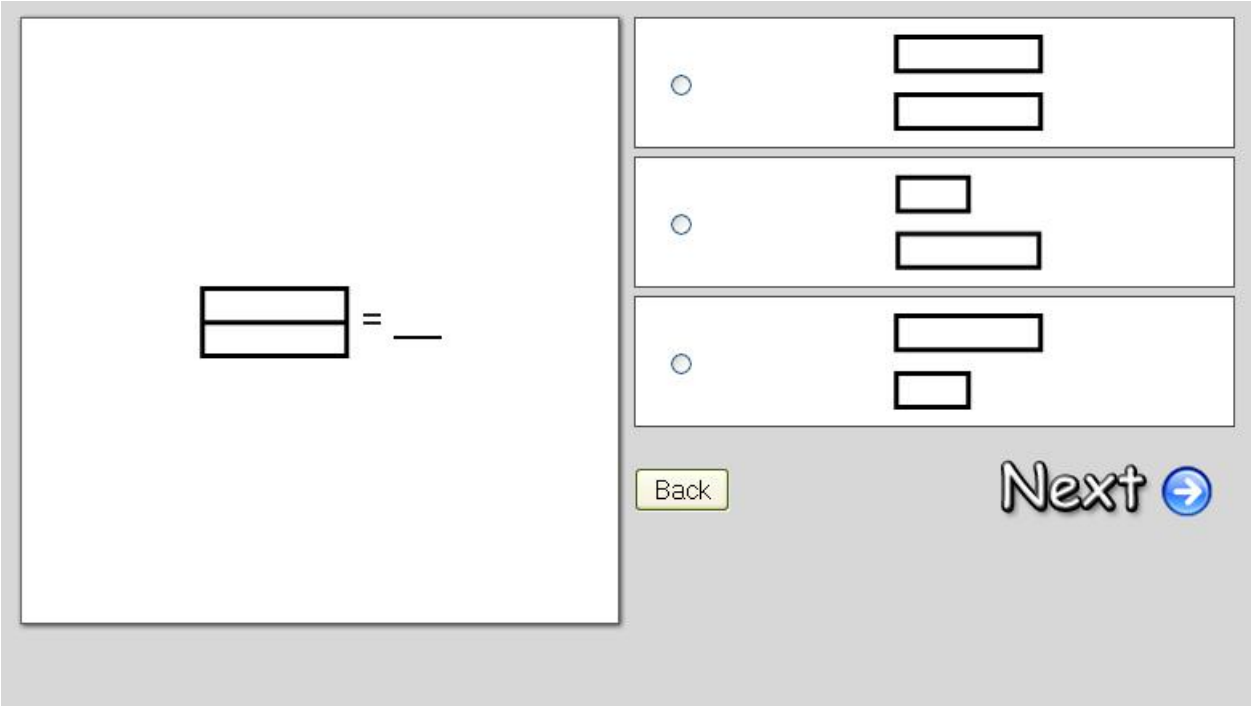

© University of Oregon Center on Teaching and Learning. All rights reserved.

Grade: Kindergarten
Focal Point: Measurement

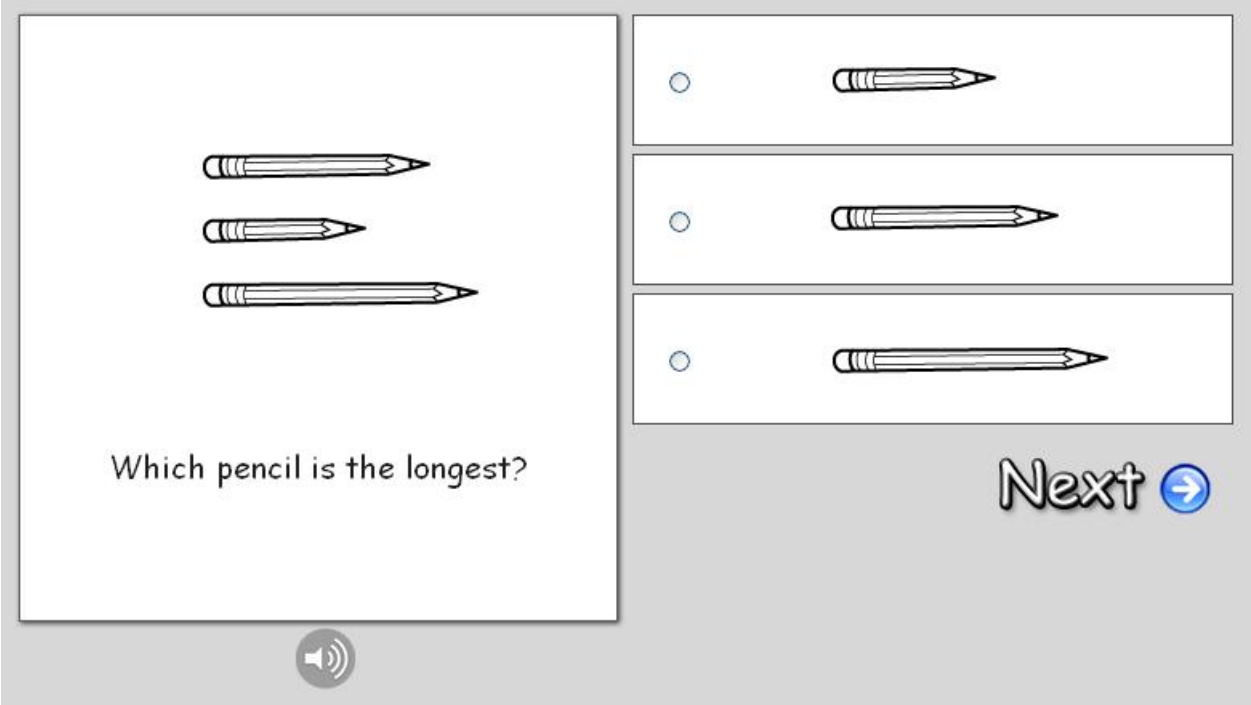

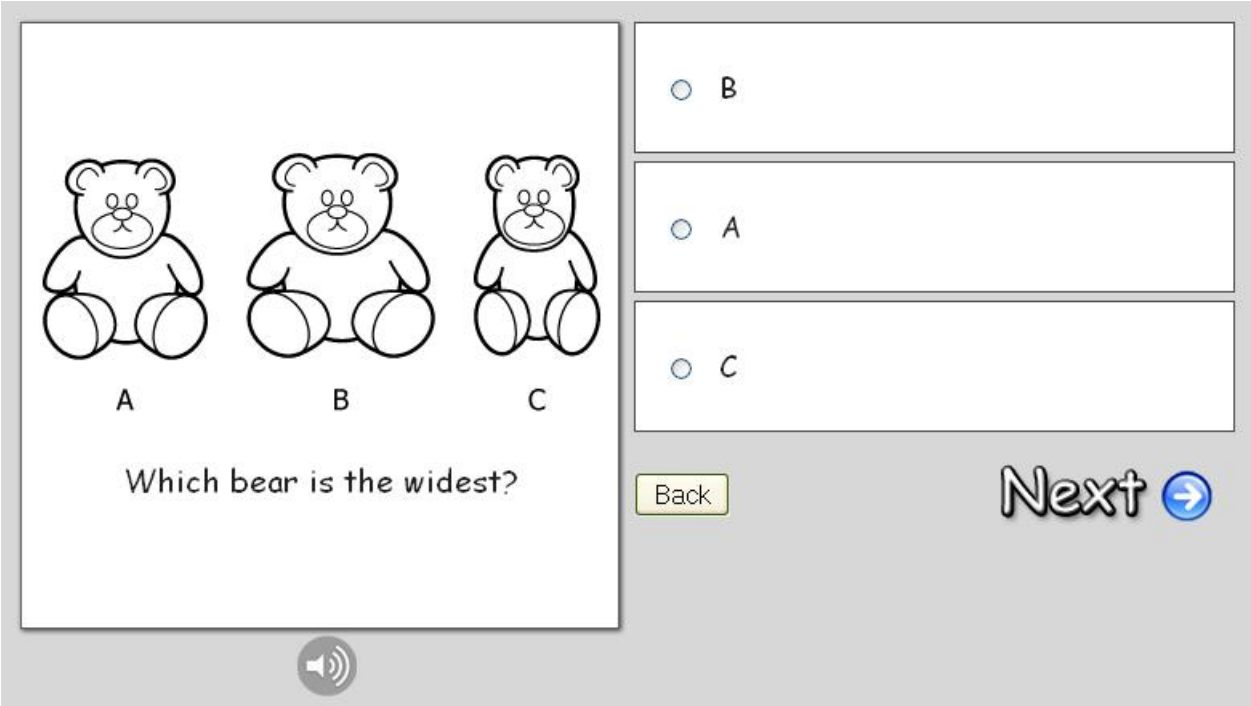

© University of Oregon Center on Teaching and Learning. All rights reserved.

Grade: Kindergarten
Focal Point: Number and Operations

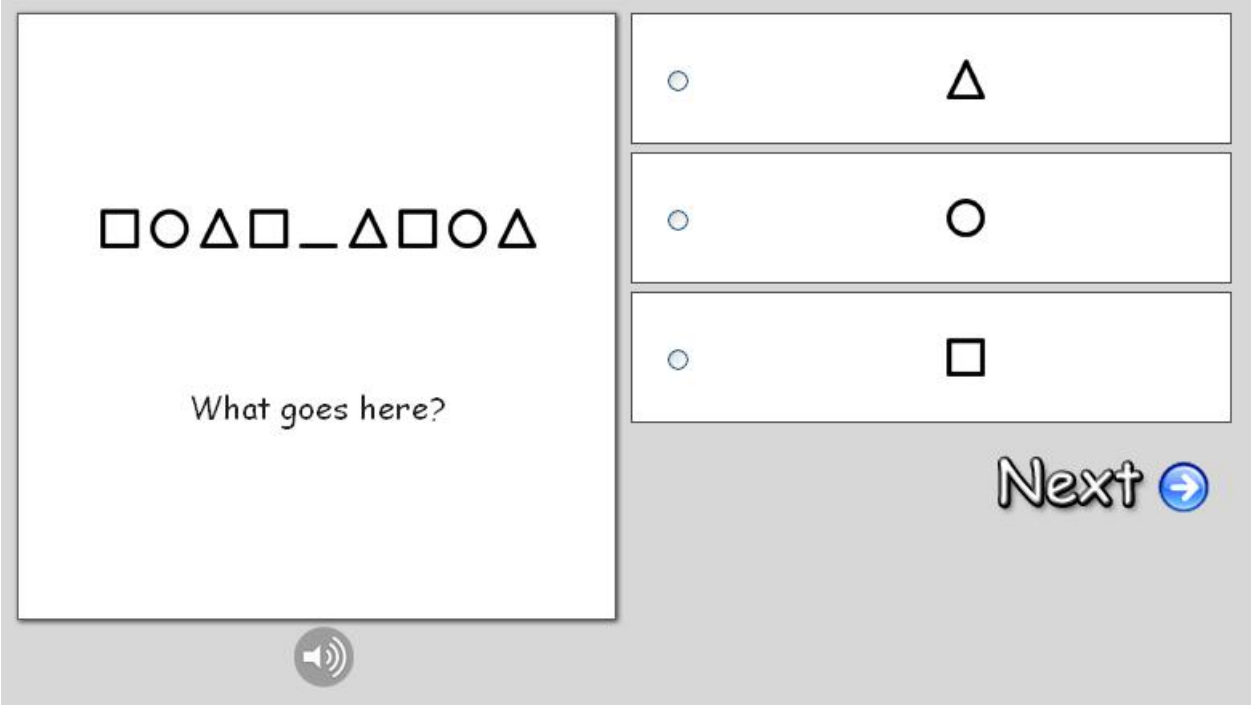

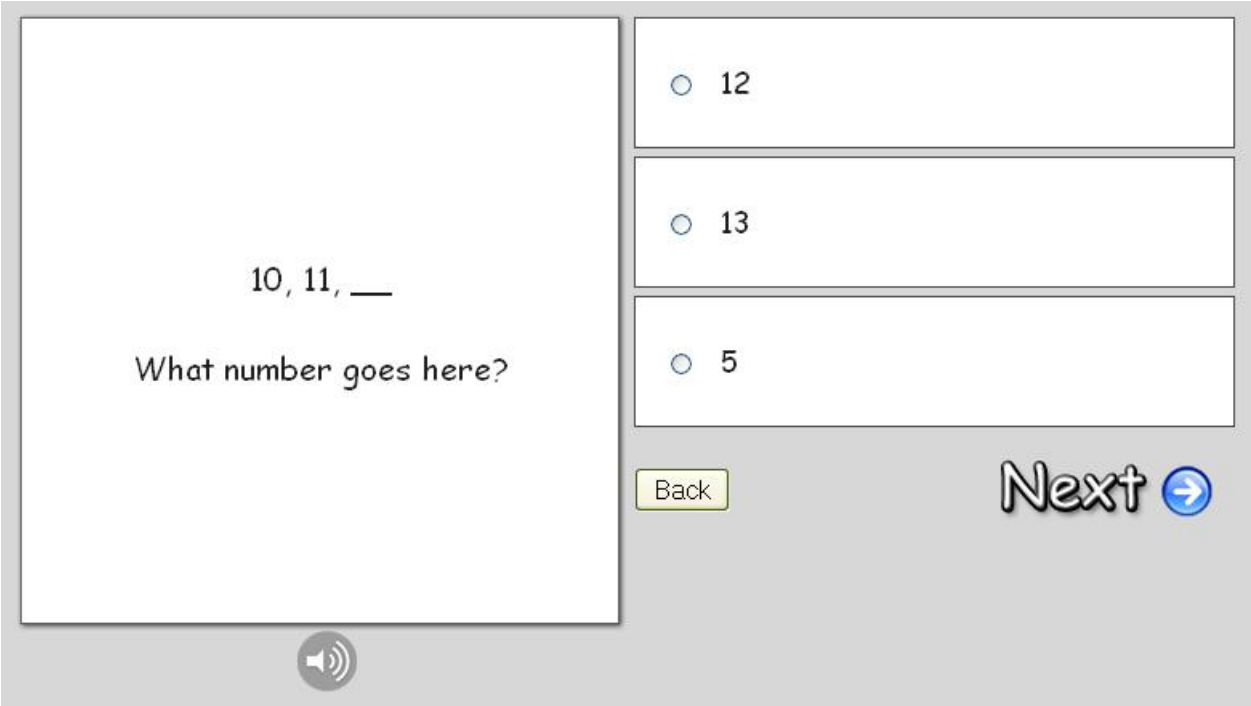

© University of Oregon Center on Teaching and Learning. All rights reserved.